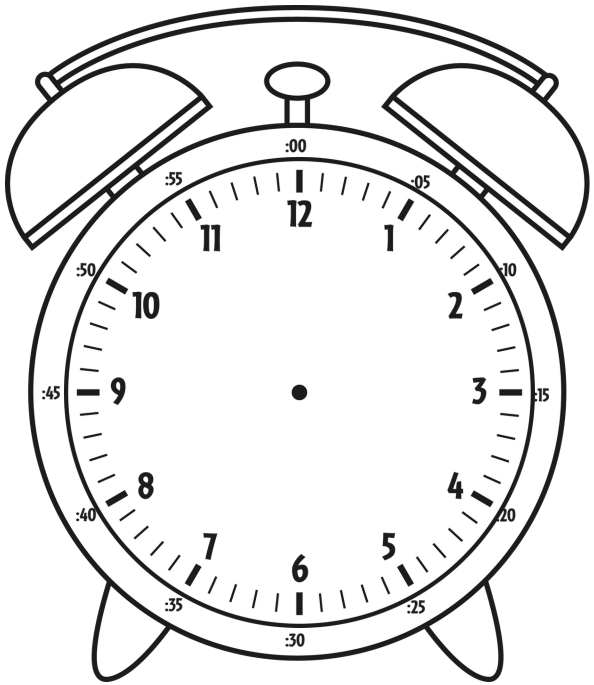

Draw the hour and minute hand to show the time below.

1 : 30

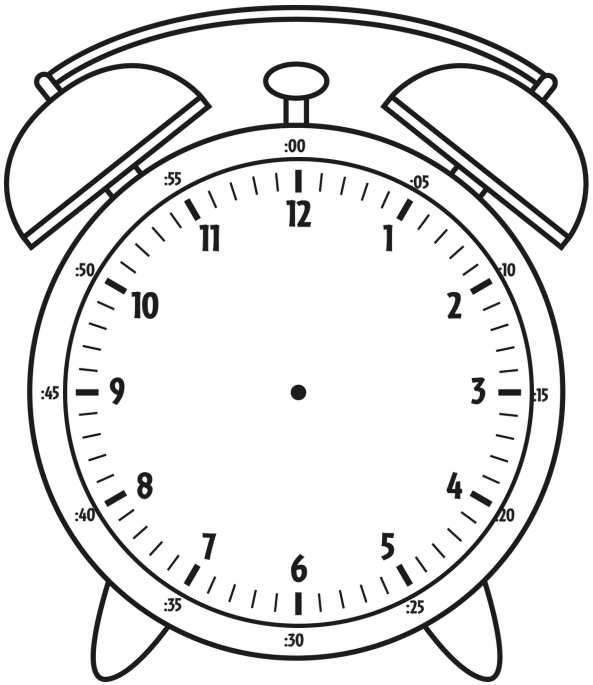

Draw the hour and minute hand to show the time below.

8 : 25

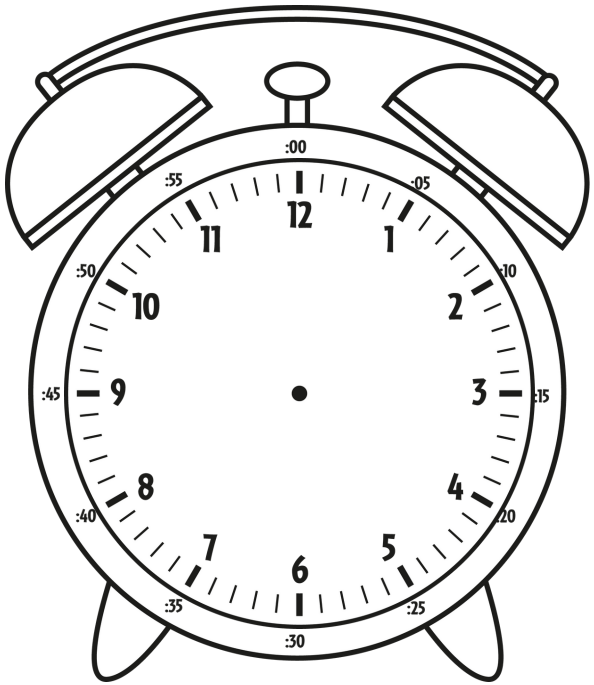

Draw the hour and minute hand to show the time below.

3 : 55

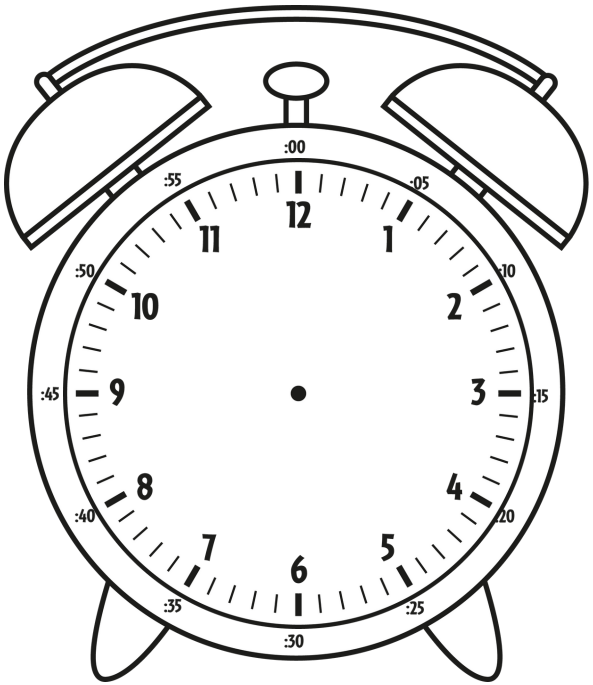

Draw the hour and minute hand to show the time below.

7 : 15

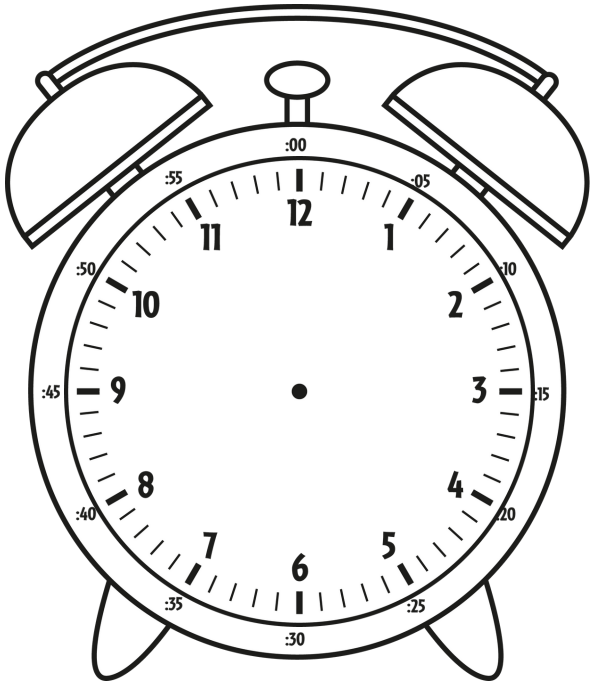

Draw the hour and minute hand to show the time below.

2 : 20

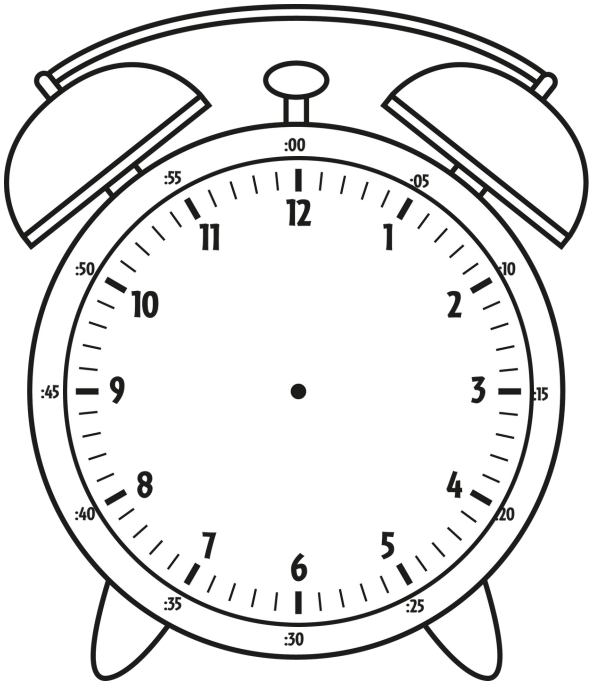

Draw the hour and minute hand to show the time below.

4 : 45

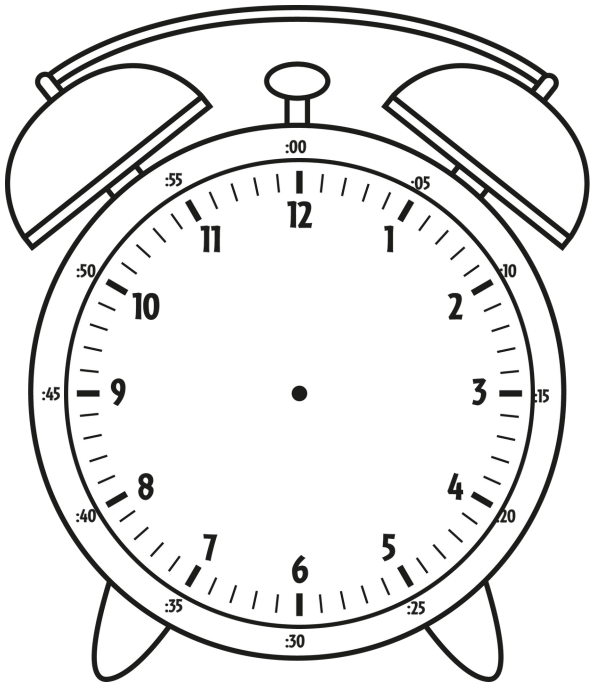

Draw the hour and minute hand to show the time below.

6 : 00

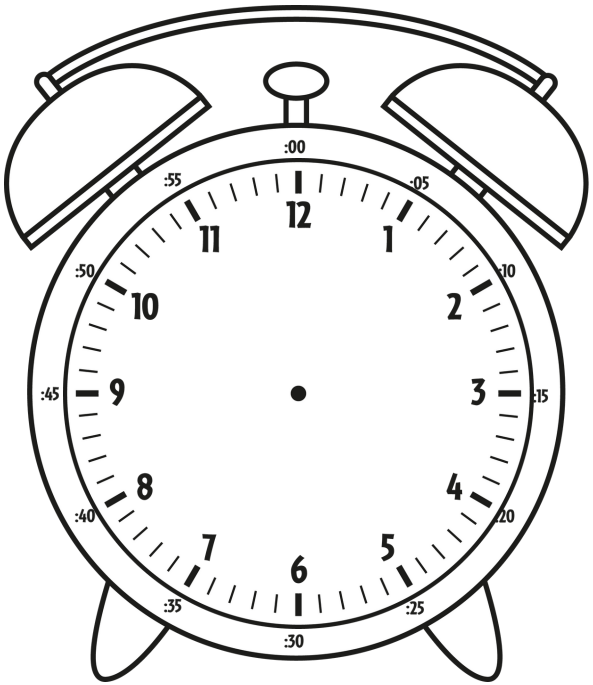

Draw the hour and minute hand to show the time below.

11 : 05

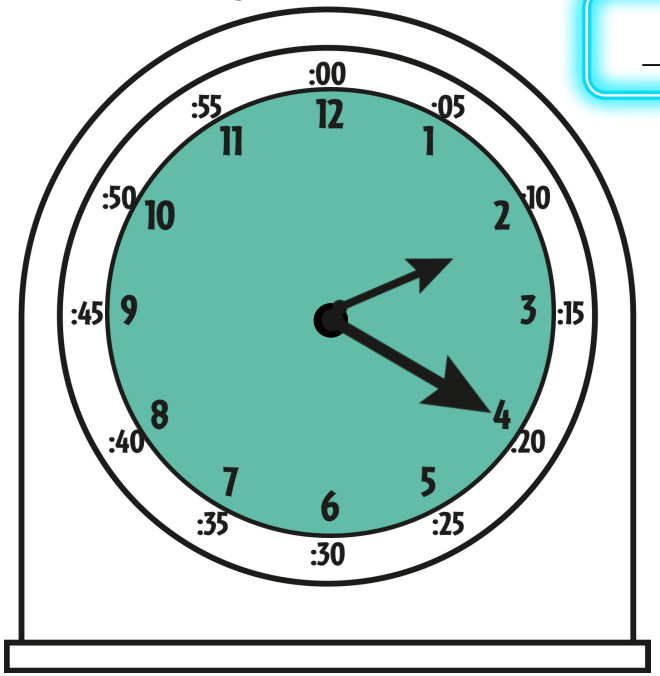

Write the digital time.

_____ : _____

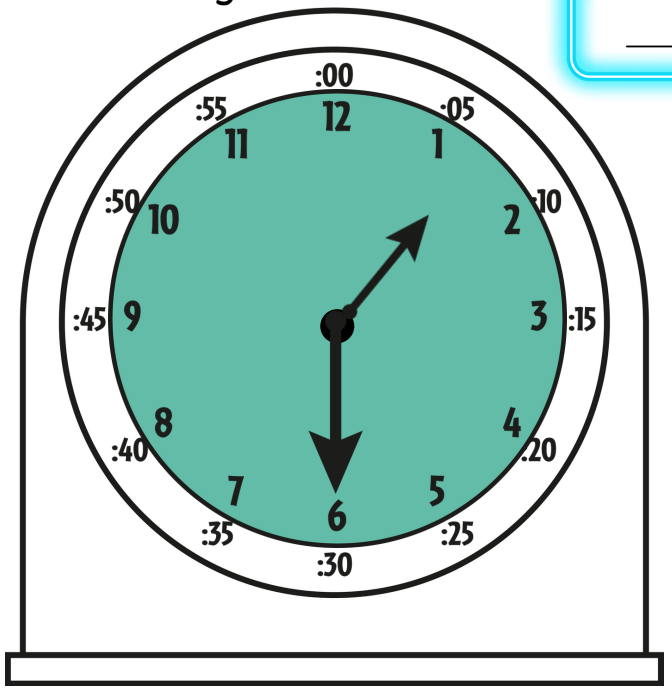

Write the digital time.

_____ : _____

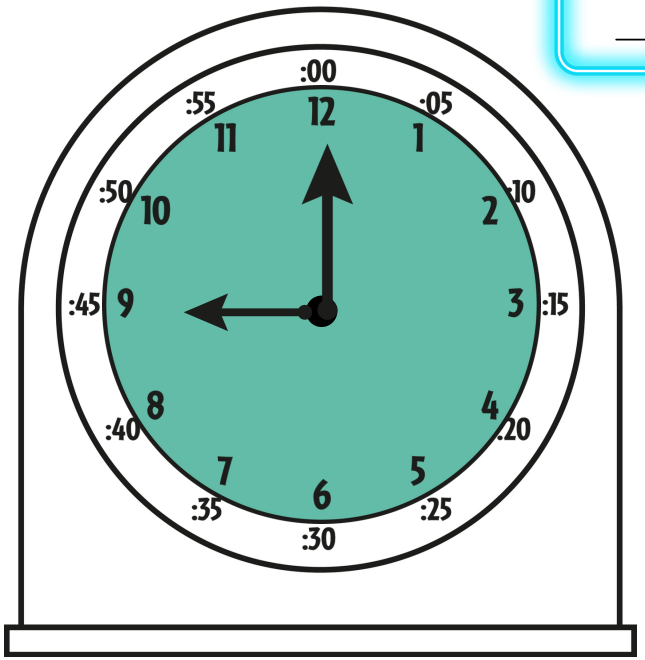

Write the digital time.

_____ : _____

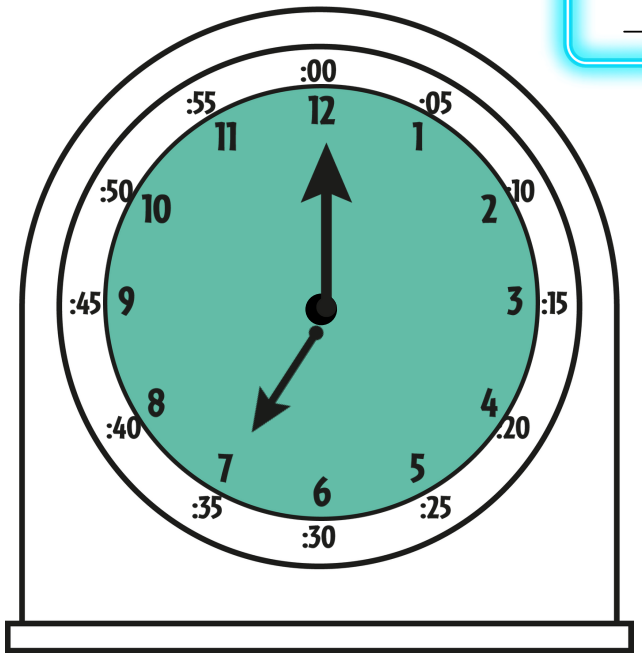

Write the digital time.

_____ : _____

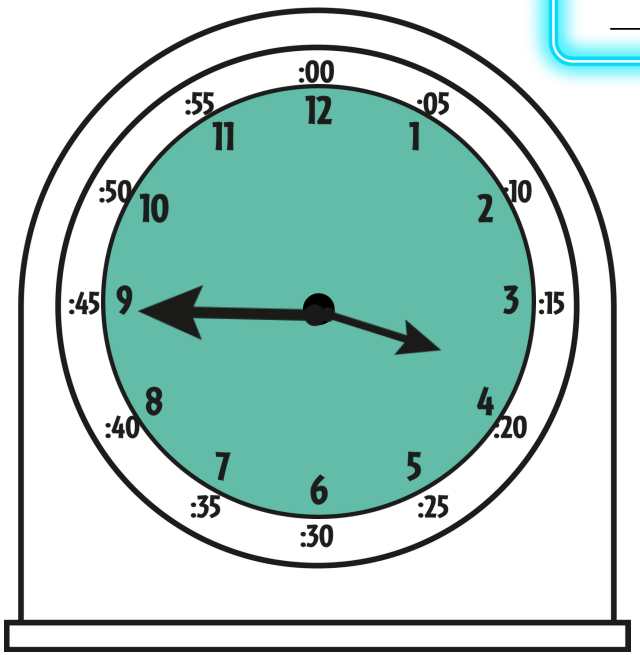

Write the digital time.

_____ : _____

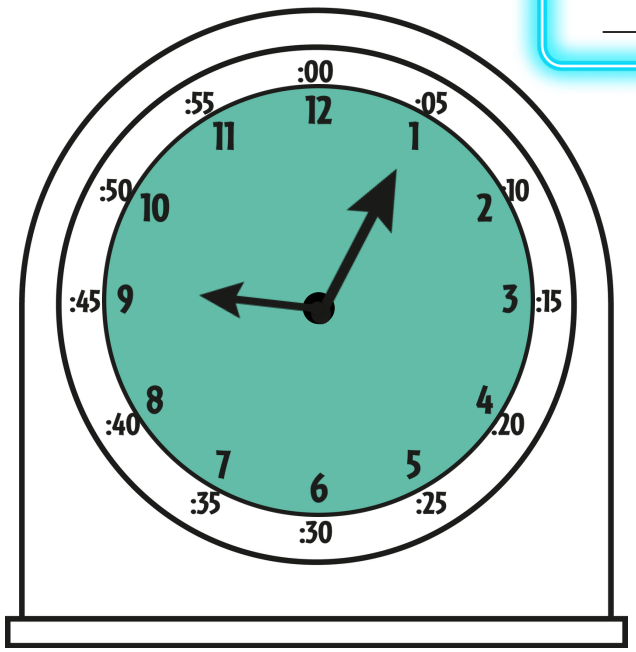

Write the digital time.

_____ : _____

Write the digital time.

_____ : _____

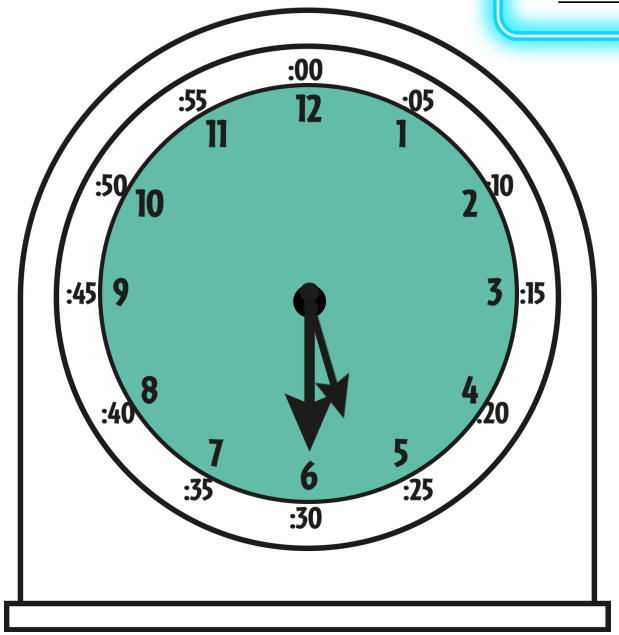

Write the digital time.

_____ : _____

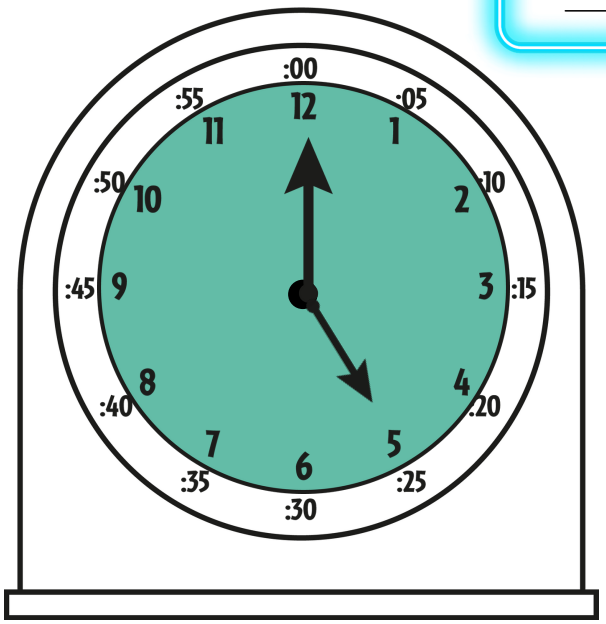

Write the digital time.

_____ : _____

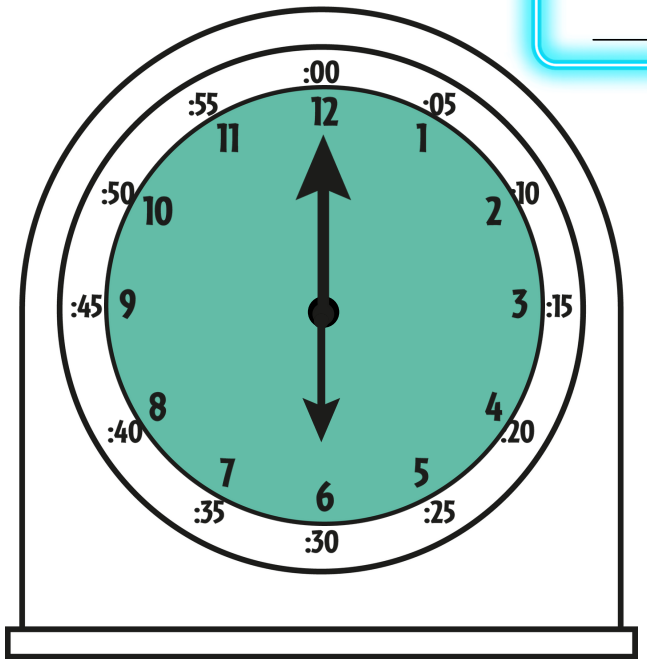

Write the digital time.

_____ : _____

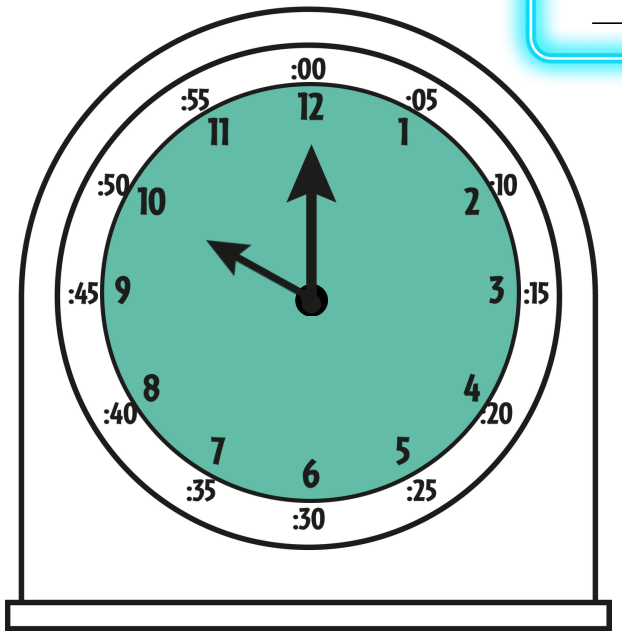

Write the digital time.

_____ : _____

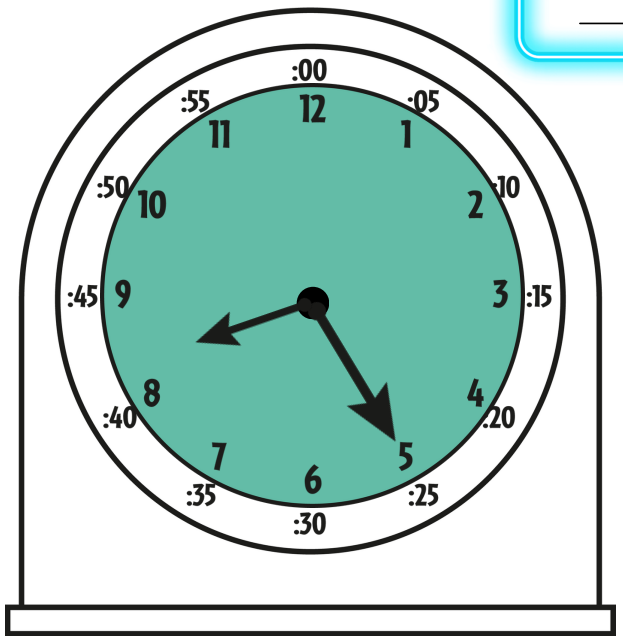

Write the digital time.

_____ : _____

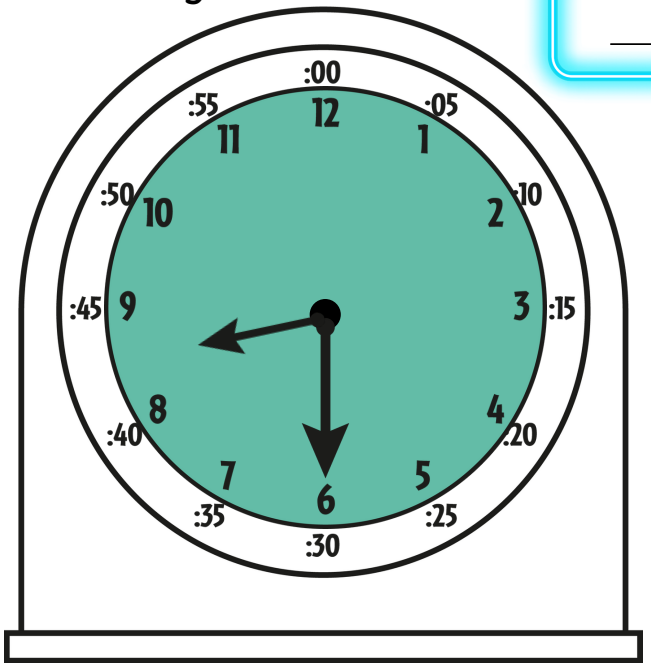

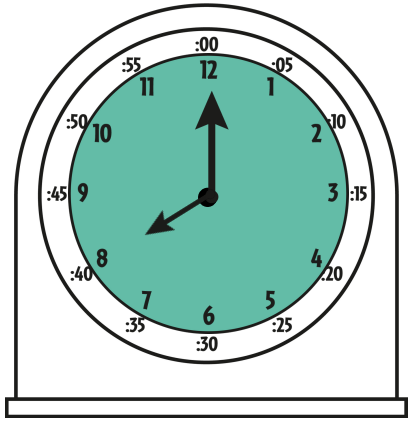

Bella wakes up at half past 7:00. She eats breakfast at 8:00. She logs in to her remote class at half past 8:00.

Look at the clock. Write what Bella does.

_____

Kelvin has Jedi lessons at 4:00. The lessons ends at half past 4:00. How much time is his lesson? Circle your answer.

half an hour.

one hour

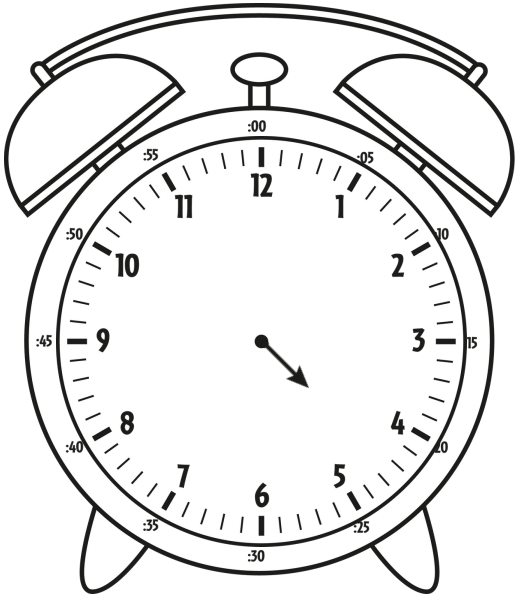

Look at the hour hand. What is the time?

- ◯ 4:00
- ◯ half past 4:00
- ◯ 5:00

Mamae gives us lunch when both the hour hand and the minute hand point to the 12. What time is lunch?

_____

Bella and Kelvin go to the backyard to play at 9:00. They play for 2 hours. What time to they go back inside?

◯ 11:00 ◯ 10:00 ◯ 7:00

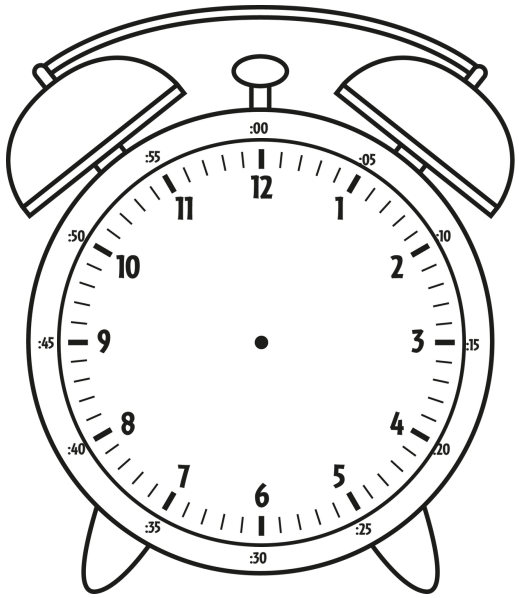

Mom wakes up at 7 o'clock. Bella and Kelvin wake up 30 minutes later. Draw to show what time Bella and Kelvin wakes up.

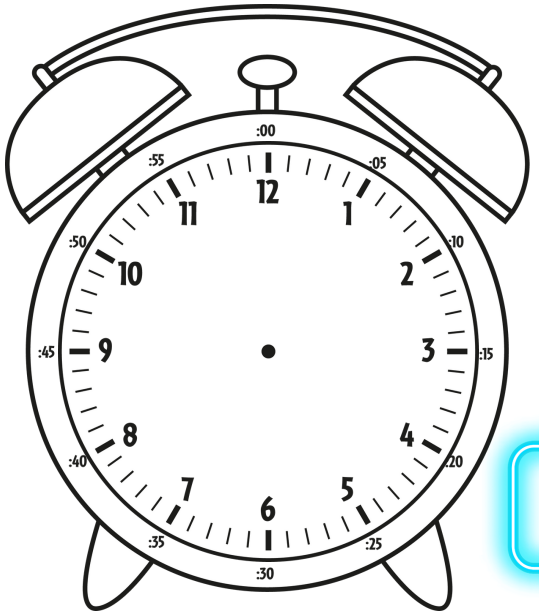

The hour hand points halfway between the 2 and 3. Draw the hour hand and the minute hand. Write the time.

_____ : _____

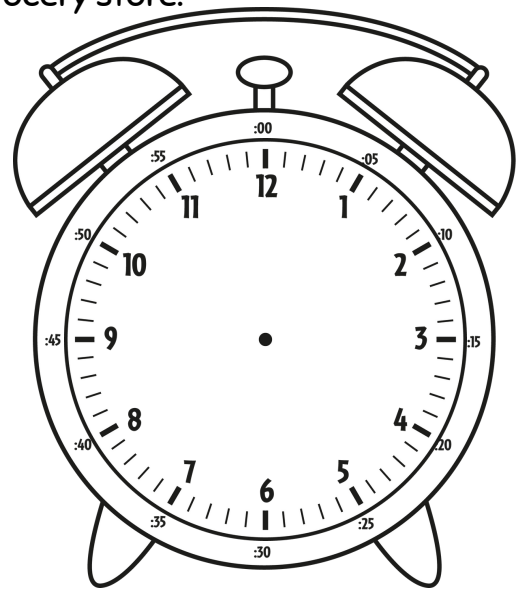

Daddy looks at the clock on the wall it shows 4:00. He goes to the grocery store 30 minutes later. Draw to show what time Daddy goes to the grocery store.

Mom watches a movie for an hour. Write how many minutes Mamae watched a movie.

_____ minutes.

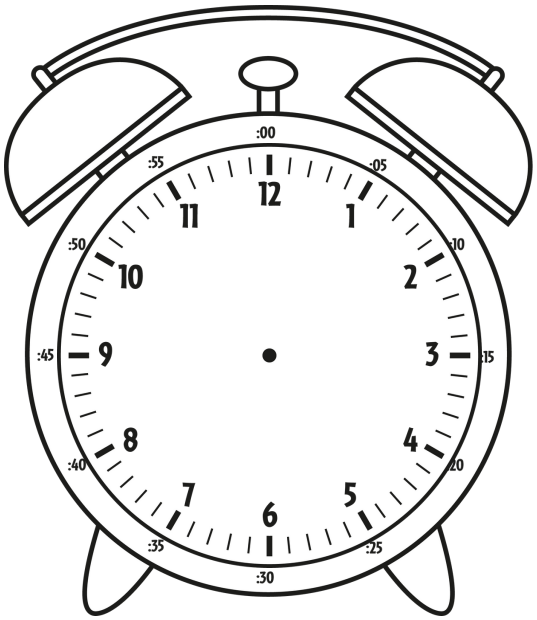

Kelvin sits down to watch cartoons at 6:00. Mom said he can watch cartoons for one and a half hour. What time does Kelvin stop watching cartoons? Draw the hour and minute hand to to show it.

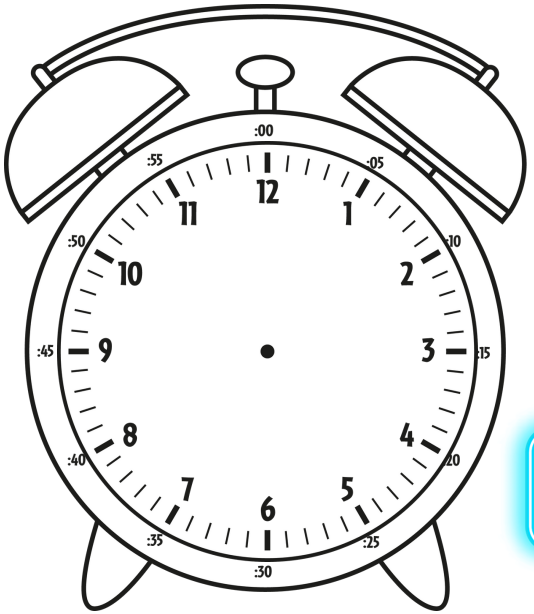

On Saturdays we wake up at 9:00 and eat breakfast 30 minutes later, Draw to show what time we eat breakfast. Write the time.

_____ : _____

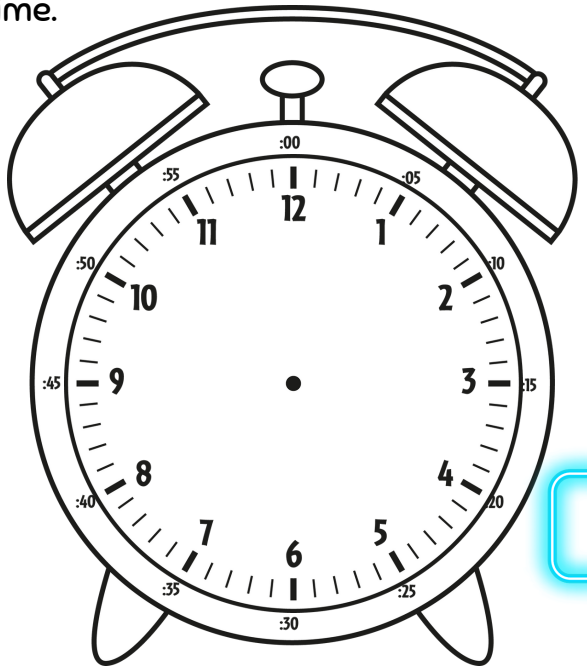

Draw to show what time you wake up on weekends. Write the time.

_____ : _____